Find the area

1. 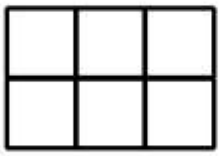 = ____ cm^2

2. 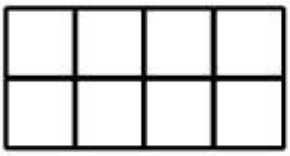 = ____ cm^2

3. 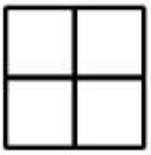 = ____ cm^2

4. 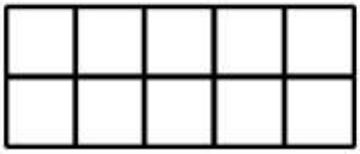 = ____ cm^2

5. 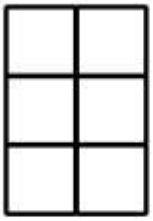 = ____ cm^2

6. 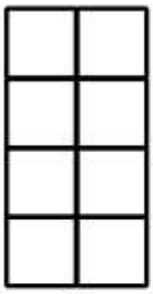 = ____ cm^2

7. 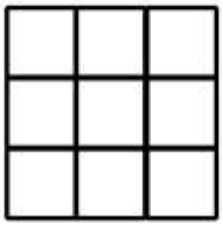 = ____ cm^2

8. 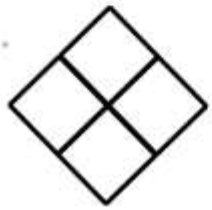 = ____ cm^2

9. 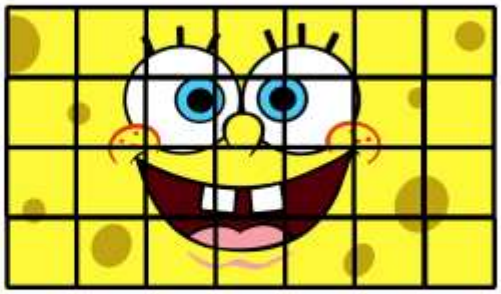 = ____ cm^2

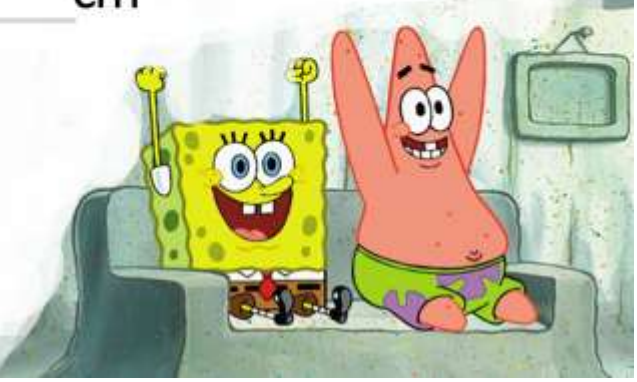

Find the area

1.

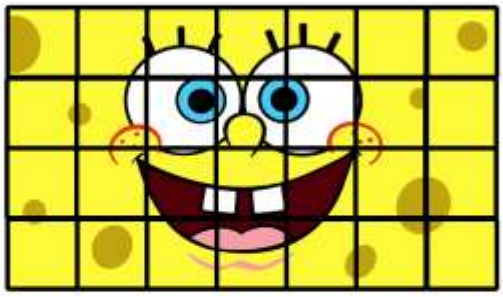

= _____

2.

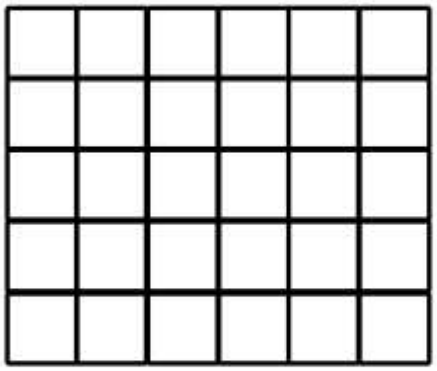

= _____

3.

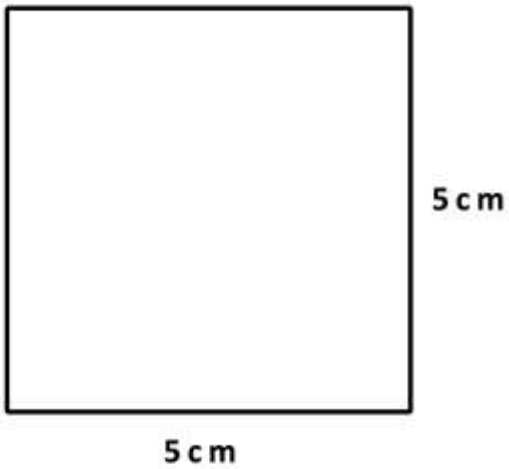

= _____

4.

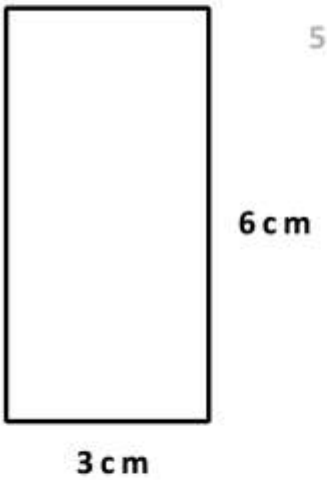

= _____

5.

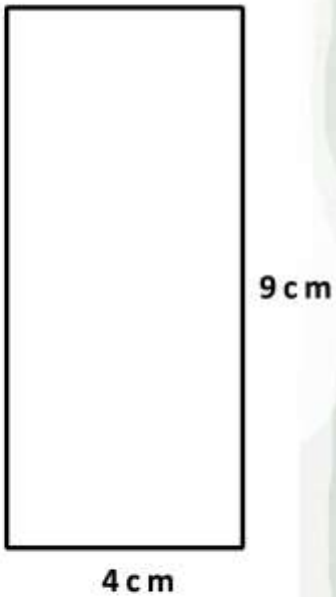

= _____

6.

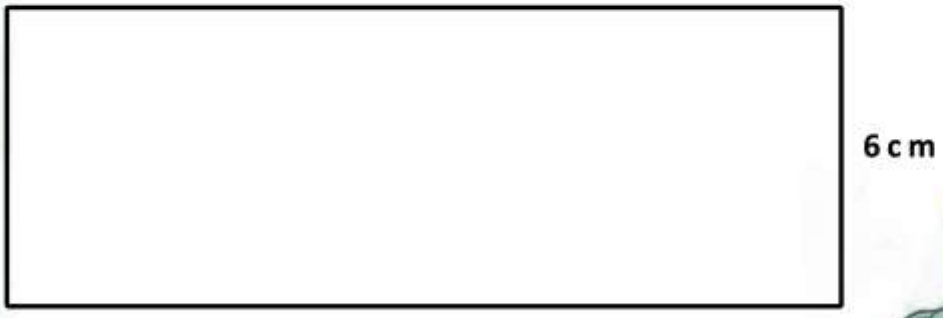

= _____

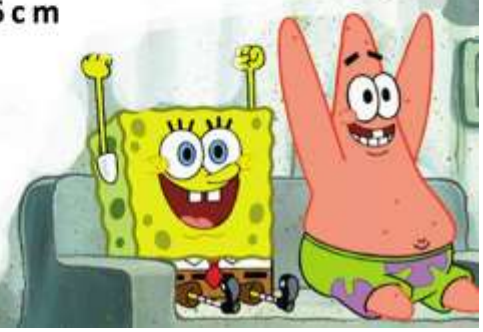

Find the area

1.

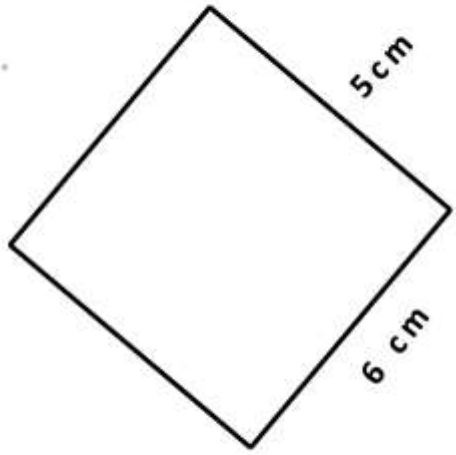

= _____

2.

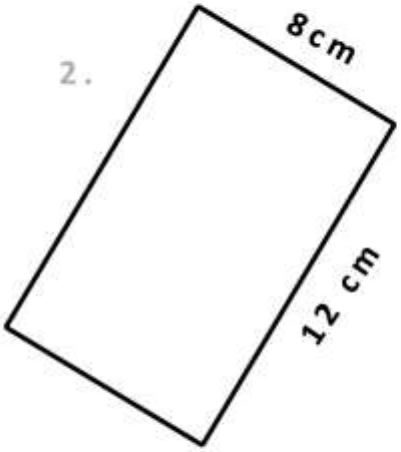

= _____

3.

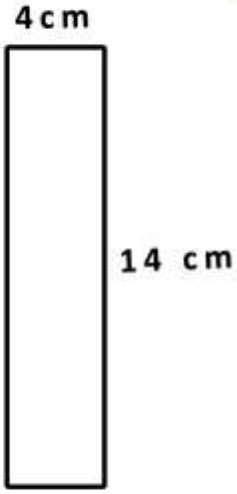

= _____

4.

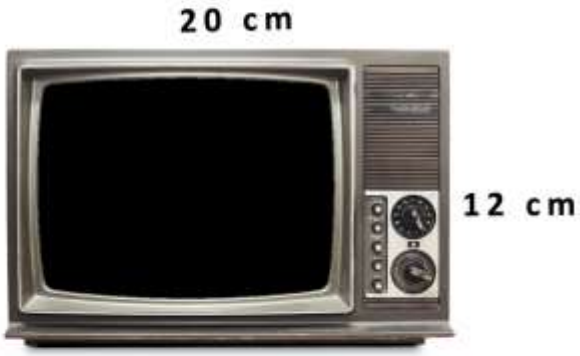

= _____

5.

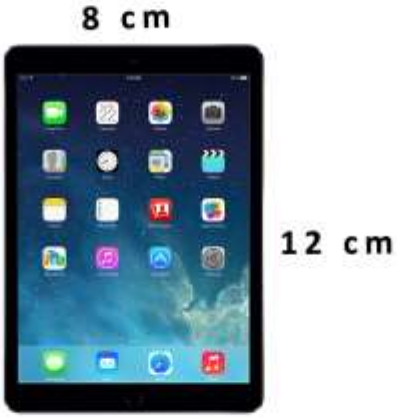

= _____

6.

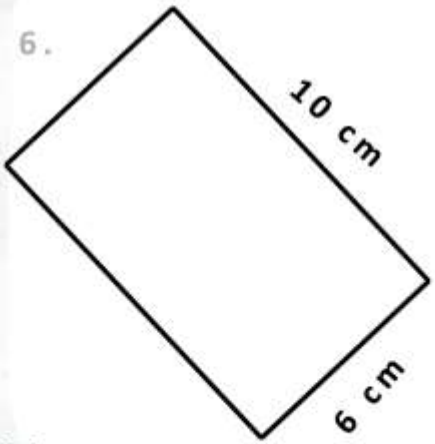

= _____

7.

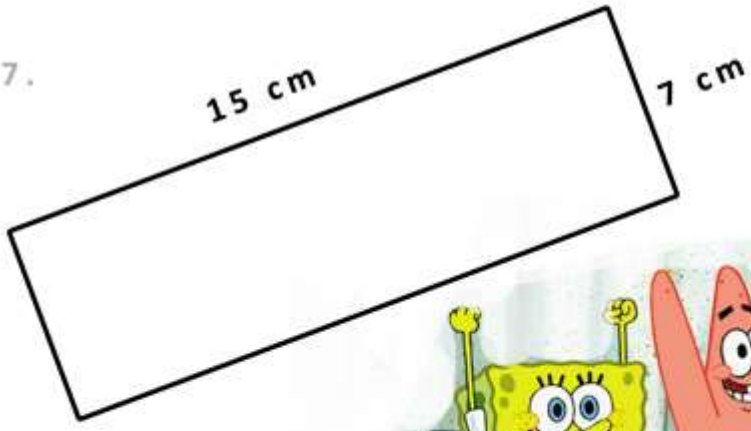

= _____

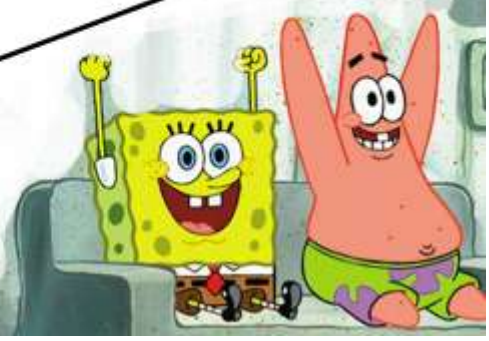